| Topic | Determination of source parameters from seismic spectra |
|---|---|
| Authors | Michael Baumbach ✞, and Peter Bormann (formerly GeoForschungsZentrum Potsdam, Telegrafenberg, D-14473 Potsdam, Germany); E-mail: pb65@gmx.net |
| Version | September 1999 |

## 1 Aim

This exercise shows how to estimate the source parameters seismic moment, size of the rupture plane, source dislocation and stress drop from data in the frequency domain only and how the results depend on the underlying model assumptions. These parameters could also be estimated in the time domain. However, for estimation in the time domain the records have to be converted into true ground motion (displacement) records. This may be a problem if the bandwidth of the recording system is limited (e.g., short-period records) or if the phase response of the system is not well known. For estimation in the frequency domain only the amplitude response of the instrument is needed.

## 2 Data

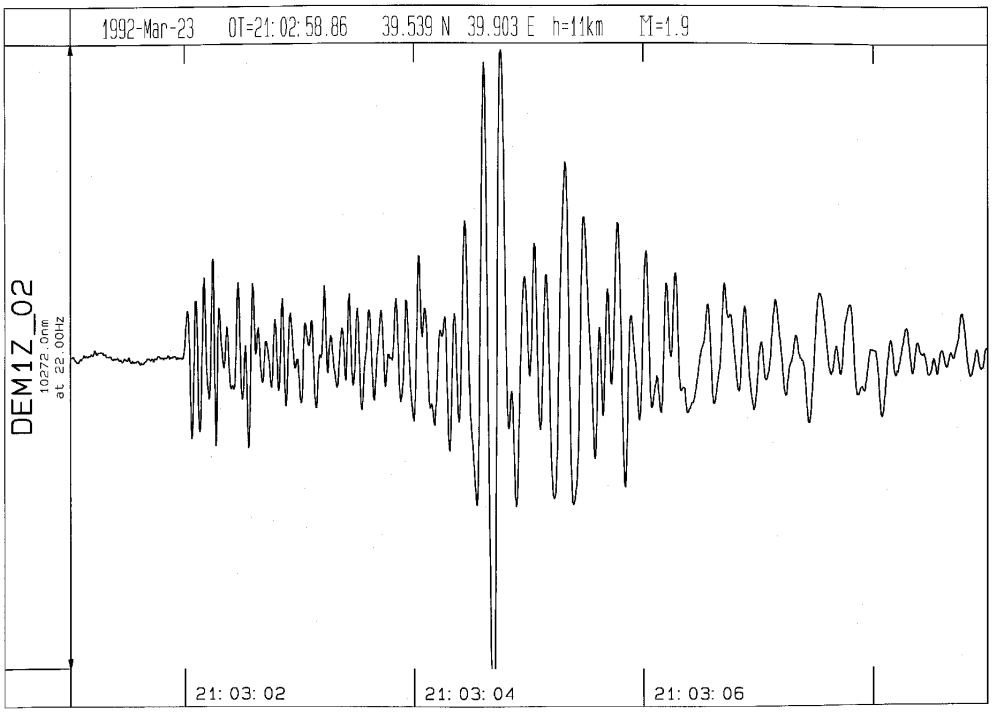

Figure 1 shows a velocity record (vertical component) of an aftershock of the 1992 Erzincan earthquake (Turkey). Figure 2 shows the corresponding *displacement spectrum* of the P wave. The calculated spectrum was corrected for the amplitude response of the recording system (which includes both response of the velocity seismometer and the anti-aliasing filter of the recorder). Furthermore, the P-wave spectrum was corrected for attenuation, $\exp(i\omega t/2Q_p)$. $Q_p$ had been estimated beforehand from coda $Q_c$- observations in the area under study assuming that $Q_p = 2.25\ Q_c$. This is a good approximation under the assumption that $v_p/v_s = 1.73$, $Q_c = Q_s$ and the pure compressional $Q_\kappa$ ($\kappa$ - bulk modulus) is very large ($\rightarrow \infty$). In Figure 2 also the noise spectrum, treated in the same way as the P-wave spectrum, was computed and plotted in order to select the suitable frequency range for analysis (with signal-to-noise ratio SNR > 3).

At low frequencies typical P- and S-wave spectra approach a constant amplitude level $u_o$ and at high frequencies the spectra show a decay that falls off as $f^{-2}$ to $f^{-3}$. Plotted on a log-log scale the spectrum can be approximated by two straight lines. The intersection point is the corner frequency $f_c$. $u_o$ and $f_c$ are the basic spectral data from which the source parameters will be estimated. Event and material data required for further calculations are the epicentral distance $\Delta$, the source depth h, the rock density $\rho$, the P-wave velocity $v_P$, and the averaged radiation pattern $\Theta$ for P waves. Respective values are given under 3.1 below. Other needed parameters can then be calculated.

**Note:** The apparent increase of spectral amplitudes in Figure 2 for f > 35 Hz is not real but due to anti-aliasing filtering of the record. Thus, this increase should not be considered in the following analysis.

**Figure 1** Record of an Erzincan aftershock (vertical component). For the indicated P-wave window the displacement spectrum shown in Figure 2 has been calculated.

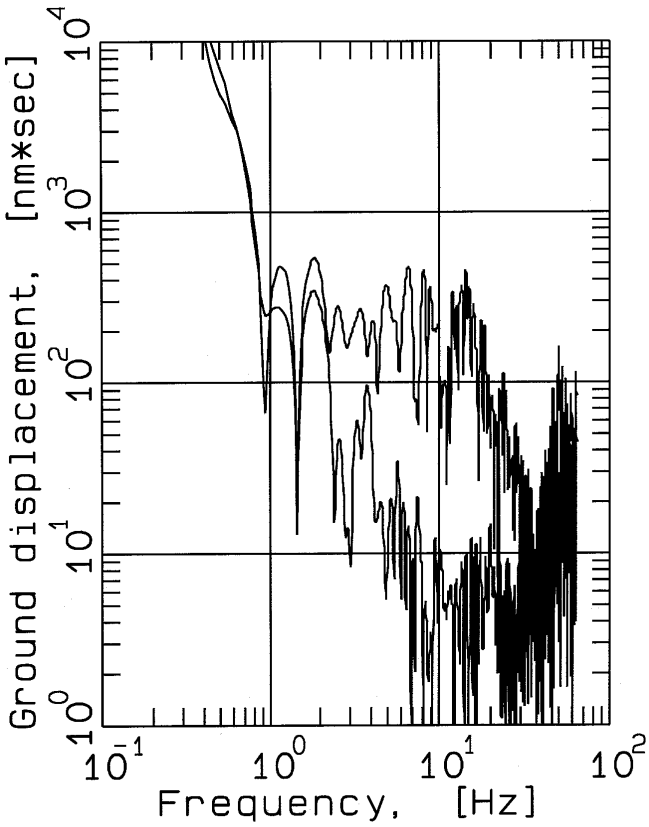


**Figure 2** P-wave spectrum (upper curve) and noise spectrum (lower curve) of the record shown in Figure 1, corrected for the instrument response and attenuation.

# 3 Procedures

The parameters to be estimated are:

- Seismic moment $M_o = \mu \bar{D} A$ (1)
  (with $\mu$ - shear modulus; $\bar{D}$ - average source dislocation; A - size of the rupture plane)
- Source dislocation $\bar{D}$
- Source dimension (radius R and area A)
- Stress drop $\Delta\sigma$

## 3.1 Seismic moment $M_o$

Under the assumption of a homogeneous Earth model and constant P-wave velocity $v_p$, the seismic moment $M_0$ can be determined from the relationship:

$$M_0 = 4 \pi r v_p^3 \rho u_o / ( \Theta S_a ) \quad (2)$$

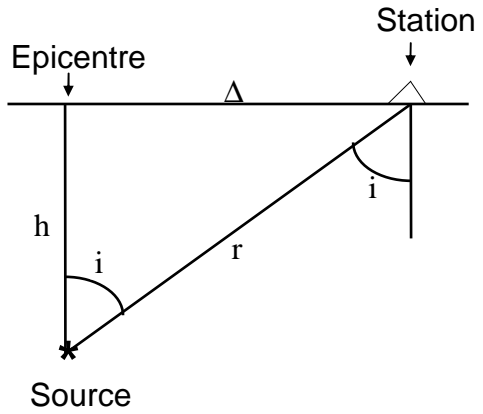

with r – hypocentral distance, $\rho$ - density, $u_o$ – low-frequency level (plateau) of the displacement spectrum, $\Theta$ - average radiation pattern and $S_a$ surface amplification for P waves.

In the exercise we use the following values: density $\rho = 2.7$ g/cm$^3$

P-wave velocity $v_p = 6$ km/sec

source depth $h = 11.3$ km

epicentral distance $\Delta = 18.0$ km

hypocentral distance (travel path) $r = \sqrt{( h^2 + \Delta^2 )}$

incidence angle $i = \arccos ( h / r )$

free surface amplification $S_a$ for P waves

averaged radiation pattern $\Theta = 0.64$ for P waves.

**Note** the differences in dimensions used! $M_0$ has to be expressed in the unit Nm = kg m$^2$ s$^{-2}$. $S_a$ can be determined by linear interpolation between the values given in Table 1. They were computed for the above given constant values of $v_p$ and $\rho$ (homogeneous model) and assuming a ratio $v_p/v_s = 1.73$. i is the angle of incidence, measured from the vertical.

**Table 1** Surface amplification $S_a$ for P waves; i is the incidence angle.

| i | $S_a$ | i | $S_a$ | i | $S_a$ |
|---|---|---|---|---|---|
| 0 | 2.00 | 30 | 1.70 | 60 | 1.02 |
| 5 | 1.99 | 35 | 1.60 | 65 | 0.90 |
| 10 | 1.96 | 40 | 1.49 | 70 | 0.79 |
| 15 | 1.92 | 45 | 1.38 | 75 | 0.67 |
| 20 | 1.86 | 50 | 1.26 | 80 | 0.54 |
| 25 | 1.79 | 55 | 1.14 | 85 | 0.35 |

### 3.2 Size of the rupture plane

For estimating the size of the rupture plane and the source dislocation one has to adopt a kinematic (geometrical) model, describing the rupture propagation and the geometrical shape of the rupture area. In this exercise computations are made for three different circular models (see Table 2), which differ in the source time function and the crack velocity $v_{cr}$. $v_s$ is the S-wave velocity, which is commonly assumed to be $v_s = v_p / \sqrt{3}$.

**Table 2** Parameters of some commonly used kinematic rupture models.

| | | | |
|---|---|---|---|
| 1. Brune (1970) | $v_{cr} = 0.9\ V_s$ | $K_p = 3.36$ | $K_s = 2.34$ |
| 2. Madariaga I (1976) | $v_{cr} = 0.6\ V_s$ | $K_p = 1.88$ | $K_s = 1.32$ |
| 3. Madariaga II (1976) | $v_{cr} = 0.9\ V_s$ | $K_p = 2.07$ | $K_s = 1.38$ |

The source radius R (in km) can then be computed from the relationship

$$R = v_s K_{p/s} / 2\pi\, fc_{p/s} \qquad (3)$$

with $v_s$ – shear-wave velocity in km/s, $fc_{p/s}$ – corner frequency of the P or S waves, respectively, in Hz and $K_p$ and $K_s$ being the related model constants and $v_s$. The differences in $K_p$ and $K_s$ between the various models are due to different assumptions with respect to crack velocity and the rise time of the source-time function. Only $K_p$ has to be used in the exercise (P-wave record!). The size of the circular rupture plane is then

$$A = \pi R^2. \qquad (4)$$

### 3.3 Average source dislocation $\overline{D}$

According to (1) the average source dislocation is

$$\overline{D} = M_0 / (\mu A). \qquad (5)$$

Assuming $v_s = v_p/1.73$ it can be computed knowing $M_0$, the source area A and the shear modulus $\mu = v_s^2 \rho$.

### 3.4 Stress drop

The static stress drop $\Delta\sigma$ describes the difference in shear stress on the fault plane before and after the slip. According to Keilis-Borok (1959) the following relationship holds for a circular crack with a homogeneous stress drop:

$$\Delta\sigma = 7\, M_0 / (16\, R^3). \qquad (6)$$

The stress drop is expressed in the unit of Pascal, $Pa = N\ m^{-2} = kg\ m^{-1}\ s^{-2} = 10^{-5}$ bar.

# 4 Tasks

**Task 1:**
Select in Figure 2 the frequency range $f_1$ to $f_2$ that can be used for analysis (SNR > 3):

$f_1$ = ..... Hz $f_2$ = ..... Hz

**Task 2:**
Estimate the low-frequency level, $u_o$, of the spectrum by approximating it with a horizontal line. Note in Figure 2 the logarithmic scales and that the ordinate dimension is nm s = $10^{-9}$m s.

$u_o$ = ..... m s

**Task 3:**
Estimate the exponent, n, of the high-frequency decay, $f^{-n}$ ; mark it by an inclined straight line.

n = .....

**Task 4:**
Estimate the corner frequency, $fc_p$ (the intersection between the two drawn straight lines).

$fc_p$ = ..... Hz

**Task 5:**
Calculate from the given event parameters and relationships given in 3.1 and Table 1 the values for:

r = ……km i =…….° $S_a$ = ……. $M_o$ = ……Nm.

**Task 6:**
Using the equations (3), (4), (5) and (6) calculate for the three circular source models given in Table 2 the parameters

a) source radius R and source area A,
b) shear modulus $\mu$ and average displacement $\overline{D}$ and
c) stress drop $\Delta\sigma$.

Write the respective values in Table 3

**Table 3**

| Model | R [m] | A [m$^2$] | $\overline{D}$ [m] | $\Delta\sigma$ [MPa] |
|---|---|---|---|---|
| 1. Brune | | | | |
| 2. Madariaga I | | | | |
| 3. Madariaga II | | | | |

**Note:** Since $\Delta\sigma \sim R^{-3}$ the estimate of stress drop very much depends on $f_c$, a parameter which can not be estimated very precisely from real spectral data. In the case of non-circular, e.g., rectangular fault ruptures, two corner frequencies may exist which are controlled by the width W and the length L of the rupture plane. In addition, differences in the assumed mode of crack propagation (e.g., unilateral, bilateral, or radial) and the velocity of crack propagation, $v_{cr}$, influence the parameters calculated from spectral data (see IS 3.1). Accordingly, stress-drop values may be, in the worst case, uncertain up to about two orders of magnitude. Therefore, in studying possible systematic differences in source parameters derived from spectral data for events in a given area one should always stick to using one type of model. However, one must be reasonably sure about the validity of assuming that the events have similar modes of faulting and crack propagation.

## 5 Solutions

Although individual visual parameter readings from Figure 2 might be subjective, they should not differ by more than about ± 10% from the values given here for tasks 1 to 5 but may be larger for 6. Acceptable average values for the read and calculated parameters are for:

**Task 1:** $f_1 = 2$ Hz, $f_2 = 30$ Hz

**Task2:** $u_o = 3 \times 10^{-7}$ m s

**Task 3:** n = 3

**Task 4:** $f_{cp} = 14.4$ Hz

**Task 5:** r = 21.3 km i = 58°, $S_a = 1.07$, $M_o = 6.8 \times 10^{13}$ N m

**Task 6:**

a) $R_1 = 129$ m, $A_1 = 5.23 \times 10^4$ m$^2$
$R_2 = 72$ m, $A_2 = 1.63 \times 10^4$ m$^2$
$R_3 = 79$ m, $A_3 = 1.96 \times 10^4$ m$^2$

b) $\mu = 3.24 \times 10^{10}$ kg m$^{-1}$ s$^{-2}$ $D_1 = 4.0 \times 10^{-2}$ m
$D_2 = 1.3 \times 10^{-1}$ m
$D_3 = 1.1 \times 10^{-1}$ m

c) $\Delta\sigma_1 = 13.8$ MPa
$\Delta\sigma_2 = 79.7$ MPa
$\Delta\sigma_3 = 60.3$ Mpa

**References** (see References under Miscellaneous in Volume 2)